END OF 1ST TERM EXAMS
NUMBERS FOR TOP CLASS.

NAME:_____

1. Listen and write the number.

2.

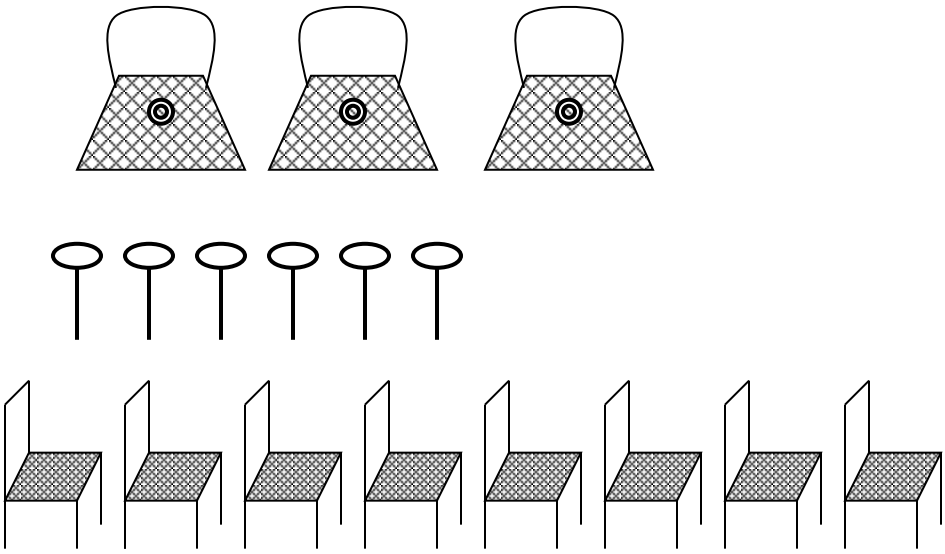

Count and write the number.

3. **Fill in the missing numbers.**

1	☐	3	☐
2	☐	4	☐
3	☐	5	☐

4. **Draw beads.**

2 =

4 =

6 =

5. **Count and tick the number.**

= | 4 | 2 | 5 |

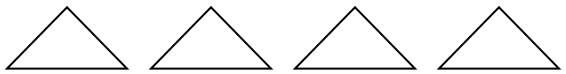

= | 3 | 9 | 4 |

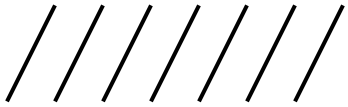

= | 7 | 8 | 1 |

6.

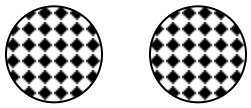

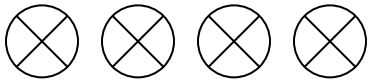

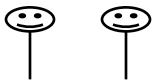

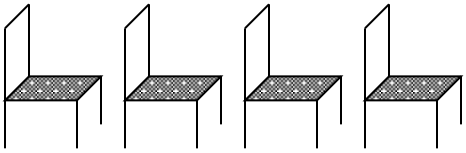

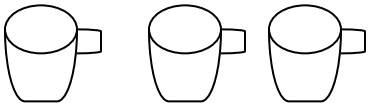

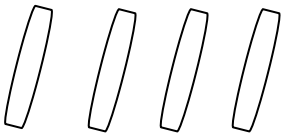

Circle the more objects.

7. Add objects.

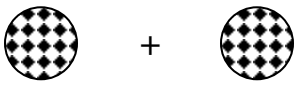 + =

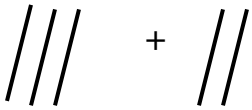 + =

C C C + C C C =

8. **Add these:**

1 + 1 = 2 + 1 = 2 + 2 =

5 + 6 =

9.

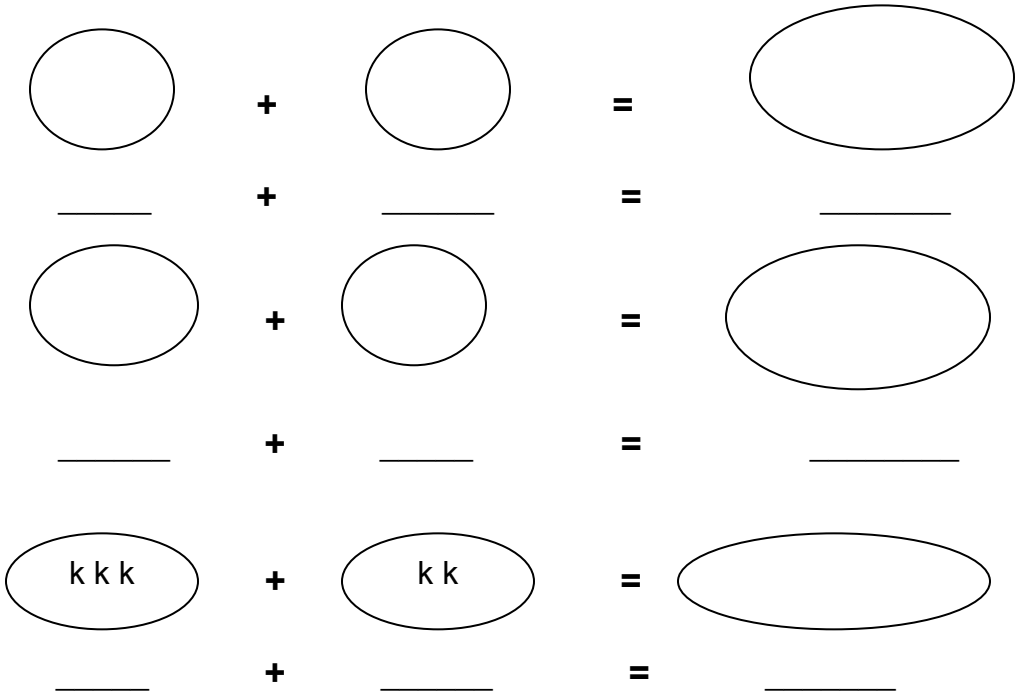

Count and fill in the number.

10. **Add these:**

1 + 1 =

2 + 1 =

2 + 2 =

5 + 6 =

11.

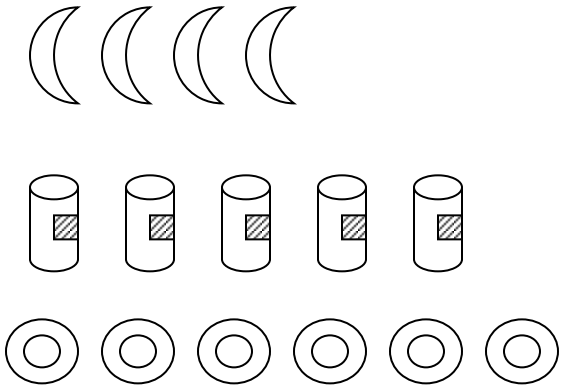

Count and match.

9

6

4

11. **Count and write the number.**

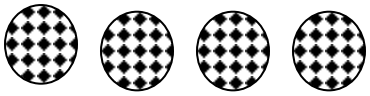

There are _____balls.

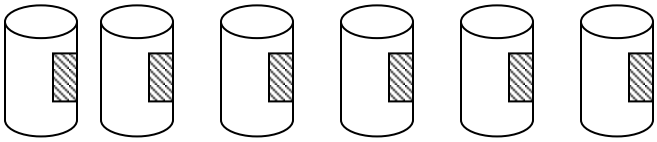

There are _____tins.

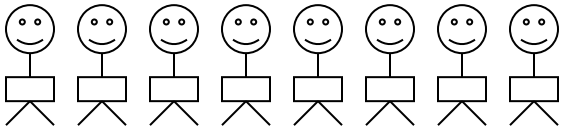

There are _____boys.

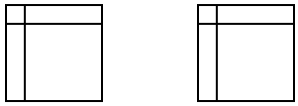

There are _____books.

12. **Match number words.**

2	zero
3	six
6	two

0 three

**** The End. ****