END OF 2ND TERM (2012) EXAMS
NUMBERS FOR TOP CLASS.

NAME:_____

1.

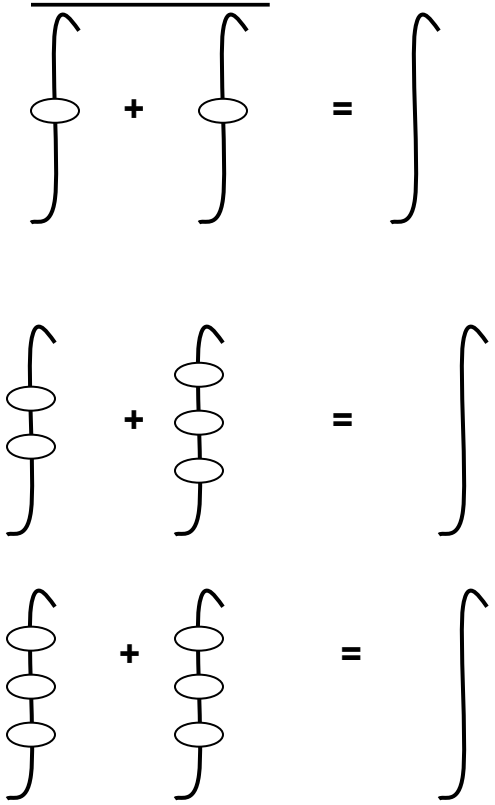

Add beads.

2. Add these numbers.

2 + 3 =

3
4
+ 2

_____

4 + 0 =

5
3
+ 4

_____

3. Write the days of the week correctly.

daysun = _____ dayMon = _____

dayThurs = _____ dayFri = _____

4.

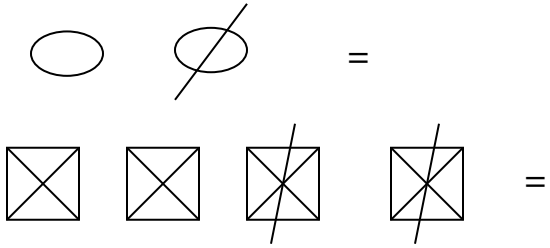

Take away.

2 - 1 =

10 - 5 =

11 - 6 =

9 - 5 =

5. Read and fill in the number.

One plus two equals three

____ + ___ = _____

Four plus three equals seven

____ + ____ = _____

6. Read and draw these sets.

A set of four bags.

A set of six cups.

A set of seven pencils.

7.

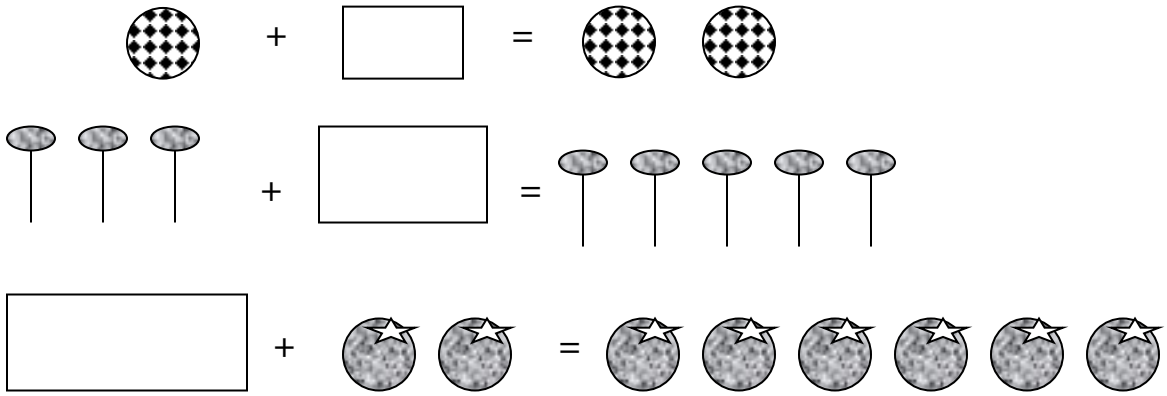

Fill in the missing objects.

(b) Fill in the missing numbers.

2 + ☐ = 4 3 + ☐ = 7

☐ + 5 = 10 ☐ + 1 = 2

8. Read and draw the shapes.

oval triangle zig-zag

9. Match number words correctly.

five	16
fourteen	7

seven 5

sixteen 14

10.

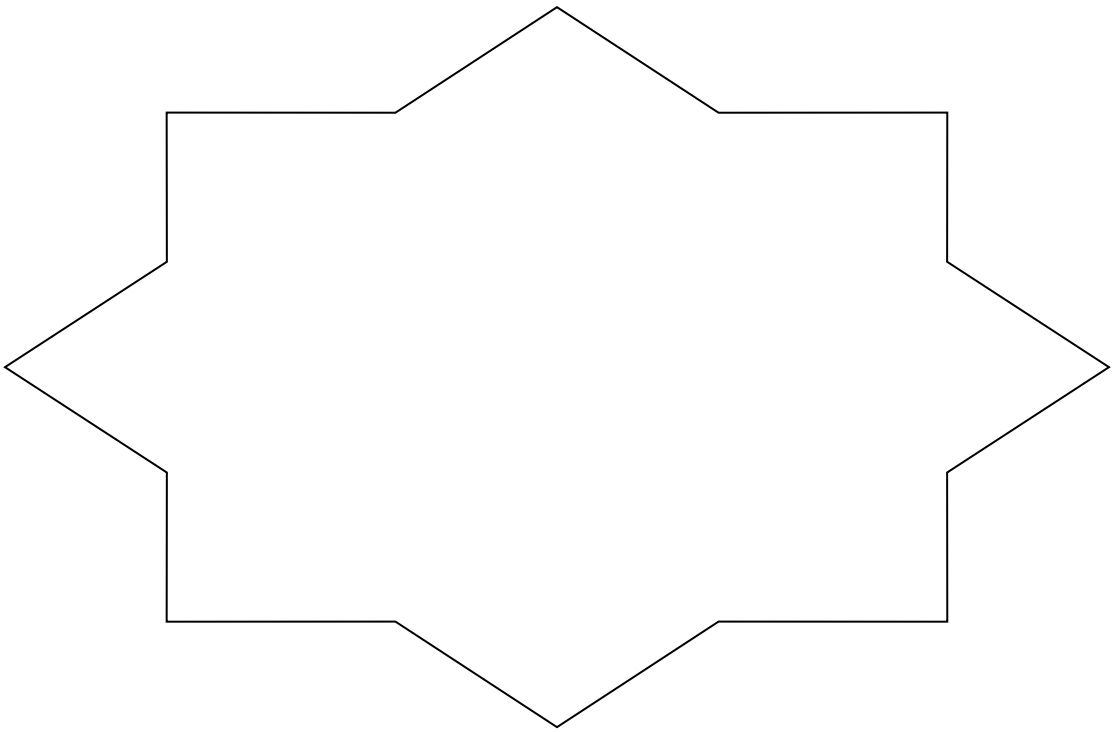

Read, count and write the number.

There are _____balls.

There are _____flowers.

There are _____sweets.

There is _____chair.

**** The End. ****