END OF 2ND TERM EXAMS
NUMBERS FOR BABY CLASS

NAME:_____

1. Listen and write the number.

2. Count and match correctly.

1

6

3

5

3. Read and shade the correct number.

1 =

2 =

4 =

4. Draw beads.

3 =

2 =

4 =

1 =

5. Fill in the missing numbers.

1 ☐ 3 ☐

2 ☐ 4 ☐

3 ☐ 5 ☐ 7 ☐

6. Count and circle the correct number.

= 1 3 4

= 7 9 4

= 8 5 7

7. Draw again.

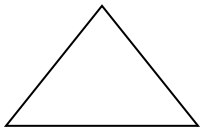	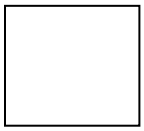		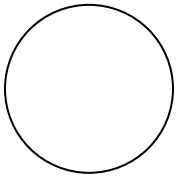

8. Circle the correct number.

9. Add objects.

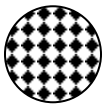 + 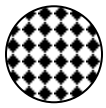 =

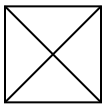 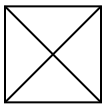 + 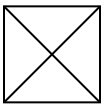 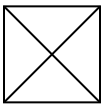 =

10. Add these numbers.

1 + 1 =

1 + 2 =

2 + 2 =

3 + 2 =

**** The End. ****